Summary on Lecture 18, February 17, 2016

Prefix Codes

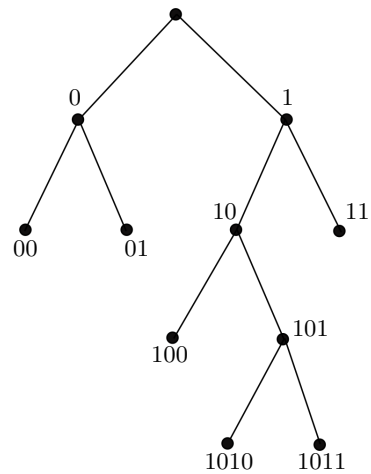

Fig. 1. Prefix code. Here $a_1 := 00$, $a_2 := 01$, $a_3 := 100$, $a_4 := 1010$, $a_5 := 1011$, $a_6 := 11$.

We choose the prefix code 00, 01, 100, 1010, 1011, 11. This set could serve as a code for the letters in an alphabet $\Sigma = \{a_1, a_2, a_3, a_4, a_5, a_6\}$ that has six letters. It is the set of leaves of a labeled binary tree in Fig. 1.

Now assume that we are given the binary string

$$11101011011000100111110010$$

We visit vertex 1, then vertex 11. Since vertex 11 is a leaf, we record 11 and return to the root. Next we visit vertices 1, 10, 101, and 1010. Since 1010 is a leaf, we record 1010 and return again to the root. Proceeding in this way, we obtain the sequence of code symbols

$$11,\ 1010,\ 11,\ 01,\ 100,\ 01,\ 00,\ 11,\ 11,\ 100,\ \text{STOP}$$

and have 10 left over which does not give any symbol encoded by the leaves. Now we suppose that we know how frequently each letter in $\Sigma = \{a_1, a_2, a_3, a_4, a_5, a_6\}$ is used in sending messages. Namely, we assume that the frequencies 10, 10, 15, 20, 20, 25 correspond to the letters $a_1, a_2, a_3, a_4, a_5, a_6$.

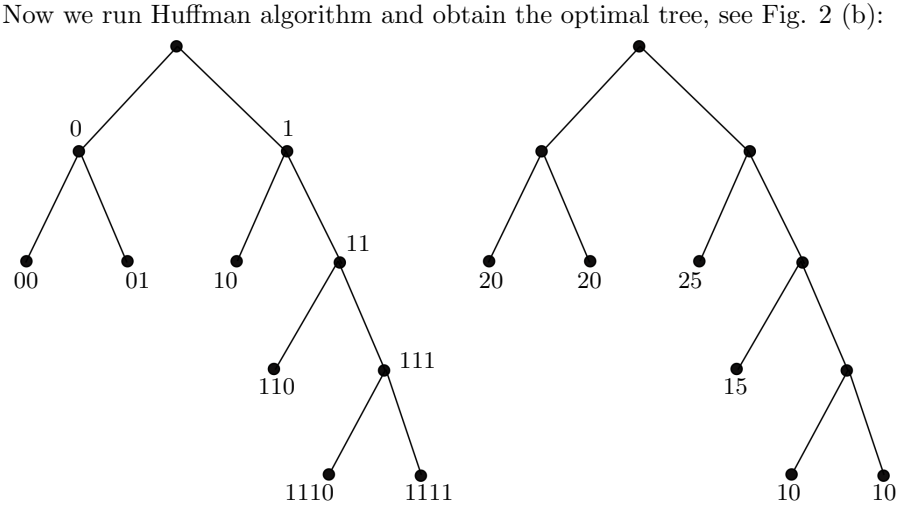

Fig. 2 (a) (b)

Then we would like to find the most efficient prefix code, i.e. we want to minimize the average length of a code message using (say, 100 letters) from Σ. Thus all we need is an **optimal binary tree for the weights** $\{10, 10, 15, 20, 20, 25\}$. Now we run Huffman algorithm and obtain the optimal tree, see Fig. 2 (b):

Then the same tree (see Fig. 2 (b)) with binary labels gives new prefix code

$$a_1 := 1110,\ a_2 := 1111,\ a_3 := 110,\ a_4 := 00,\ a_5 := 01,\ a_6 := 10.$$

This is an **optimal prefix code for given frequences.**

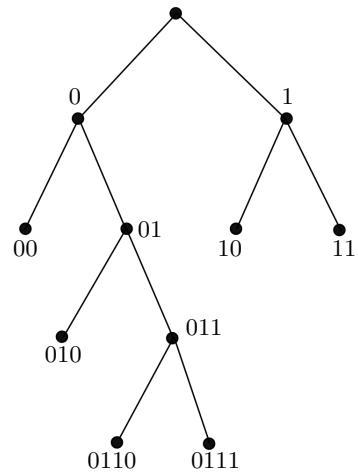

Fig. 3. Prefix code: here 00 :=A, 10 :=D, 11 :=E, 010 :=H, 0110 :=M, and 0111 :=' (the apostrophe)

Example. Here is a prefix code: $\{00, 010, 0110, 0111, 10, 11\}$ We construct a binary tree corresponding to this prefix code:

Now we decode the string

$$0101101100010110110110110 0010$$

to get the string HEMADEMEMAD (he made me mad).

Exercise 1. Decode the string:

$$1000100100010011000100000110.0101101100010110110000110 0010.0110000110001011100010101100 10.$$

Exercise 2. Assume that the letters A,D,E,H,M,' have frequences 30, 25, 27, 20, 33, 10 respectively. Find an optimal prefix code and encode the message "HEMADEMEMAD".